SUNSHINE MATH - 1
Venus, XVI

*Name:*_____

(This shows my own thinking.)

★★★ 1. Put 2, 3, 4, 6, 7 and 8 in the circles so that the sum along <u>each</u> line is 19. Use each number just once.

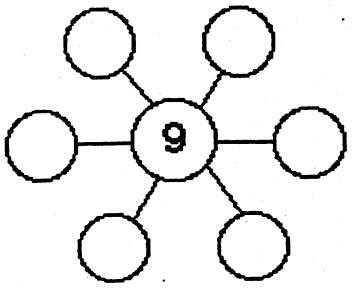

★★★ 2. Use the calendar to answer the questions.

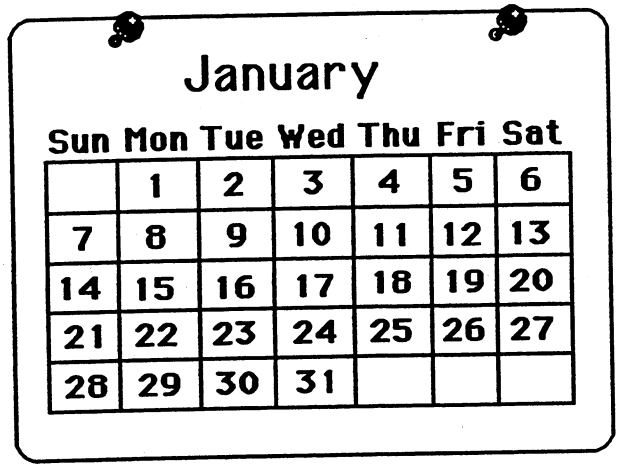

January

Sun	Mon	Tue	Wed	Thu	Fri	Sat
	1	2	3	4	5	6
7	8	9	10	11	12	13
14	15	16	17	18	19	20
21	22	23	24	25	26	27
28	29	30	31			

What date is the second Wednesday of the month?
Answer: _____

How many Saturdays are in January?
Answer: _____

What date is two days before the fourth Thursday?
Answer: _____

★ 3. What numeral do the number blocks show?

Answer: ____

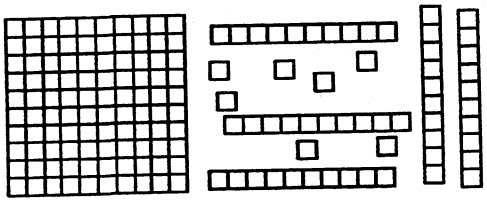

★★ 4. **On a number line,**

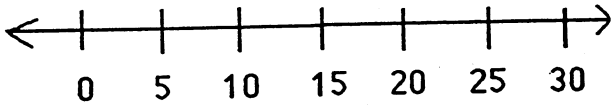

a. is 13 closer to 10 or 20? **Answer:** _____

b. is 28 closer to 20 or 30? **Answer:** _____

★★★★ 5. Use the picture graph about a class to answer the questions.

Our Favorite Subject	
art	
music	
reading	
math	

key: = 2 boys
= 2 girls

How many people like art best?
Answer: _____

How many more people like music than reading?
Answer: _____

How many boys and how many girls are in the class?

Answer: ___ boys and ___ girls

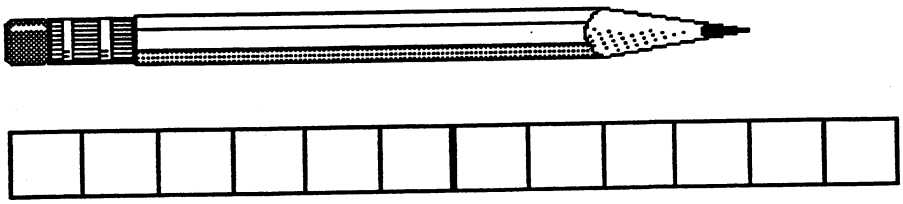

★ 6. How long is the pencil? Each box is 1 centimeter long.

Answer: _____ centimeters

★ 7. Draw a pencil that is 3 centimeters shorter than the one above:

Draw it here: